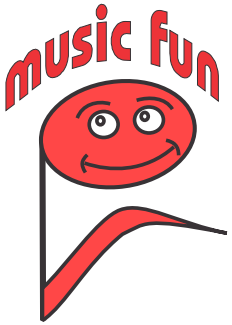

Product of Australia

Let's Learn About Notes

by Beatrice Wilder

Contents

Sheet 1	Basic Information About Notes
Sheet 2	Lines and Spaces
Sheet 3	Trace Notes
Sheet 4	Stems
Sheet 5	Note Properties
Sheet 6	Writing Music
Sheet 7	Find the Way Home
Sheet 8	Crossword Puzzle
Sheet 9	Counting Notes
Sheet 10	Notes and Beats in 4/4 time
Sheet 11	Double Puzzle
Sheet 12	Note Identification
Sheet 13	Some Sums

Copyright © Beatrice Wilder 2002
Published in 2002 by **Music Fun**
Revised in 2011

19 Millyard Lane Katoomba 2780

Phone: (02) 4782 3073

Email: info@musicfun.net.au
Web: www.musicfun.net.au

Let's Learn About Notes

Sheet 1

Basic Information About Notes

Semibreve or **Whole note**	One semibreve = 4 crotchets	Semibreve rest:	
Minim or **Half note**	Two minims = 4 crotchets	Minim rest:	
Crotchet or **Quarter note**.	Four crotchets = 1 semibreve	Crotchet rest:	
Quaver or **Eighth note**	Eight quavers = 4 crotchets	Quaver rest:	

This part of a quaver or semiquaver is called the FLAG or the TAIL

This part of a note is called the STEM

This part of a note is called the HEAD

Quavers and semiquavers can be grouped together by using BEAMS

A dot placed after a note makes it longer by half of its own length.

Let's Learn About Notes
Sheet 2

Name .....

Lines and Spaces

Notes are written on lines and in spaces.

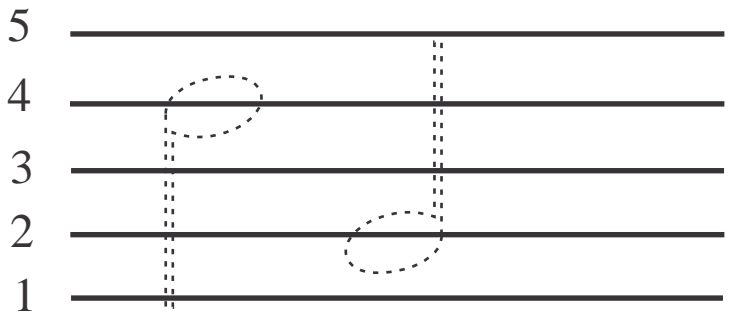

The lines are numbered from the bottom up.

What number is the bottom line? .....

What number is the top line? .....

Trace the note on the 4th line.

Trace the note on the 2nd line.

Draw a note on the 1st line.

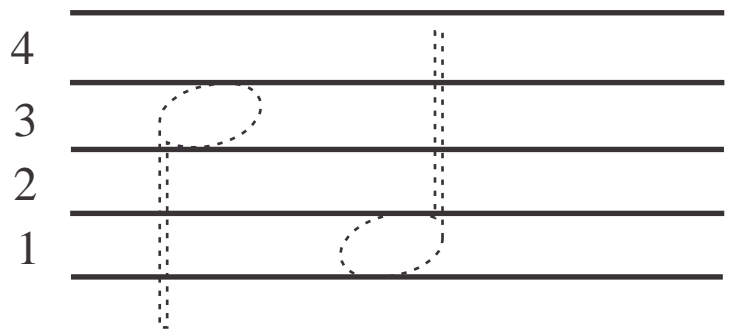

The spaces are numbered from the bottom up.

What number is the bottom space? .....

What number is the top space? .....

Trace the note in the 3rd space

Trace the note in the 1st space.

Draw a note in the 4th space.

Using your coloured pencils, draw:

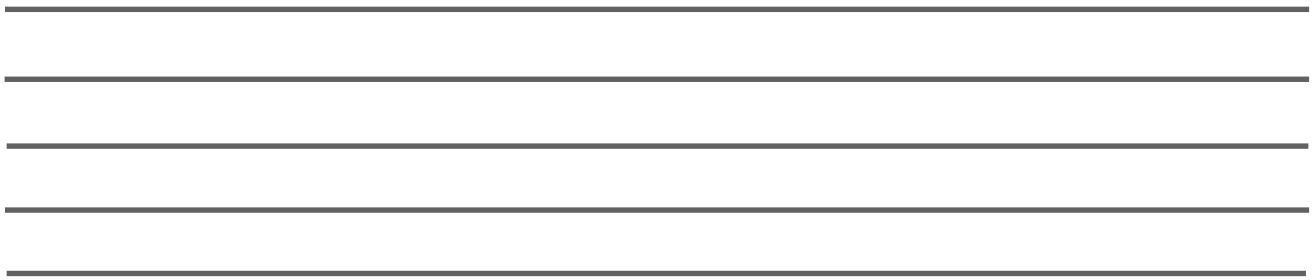

A red note in the 4th space.
A blue note on the 2nd line.
An orange note on the 5th line.
A green note in the 3rd space.
A brown note on the 1st line.
A purple note in the 2nd space.

Can you draw a pink note below the first line?

Let's Learn About Notes
Sheet 3

Name .....

Trace Notes

This is a semibreve.
It is also called a whole note
It looks a bit like a circle.
It does not have a stem is hollow in the middle.
Trace the semibreves green.

These are two minims.
Minims are also called half-notes.
They look like semibreves with stems.
They are hollow in the middle.
Trace one minim blue and the other red.

Here are two crotchets.
Crotchets are also called quarter notes.
They look like black minims.
Turn three semibreves into minims
and three semibreves into crotchets

Stems going up. Stems going down.

Trace each semibreve a different colour.

Can you turn these into minims? Use colours.

Stems going up. Stems going down.

Draw a crotchet also called a	Draw a minim also called a .....
Draw a semibreve also called a	How many minims are on this sheet? .....

Let's Learn About Notes
Sheet 4

Name .....

STEMS

Notes that are written lower than the middle line have stems that go up on the right.

Trace the minims carefully.

Trace the semibreves.

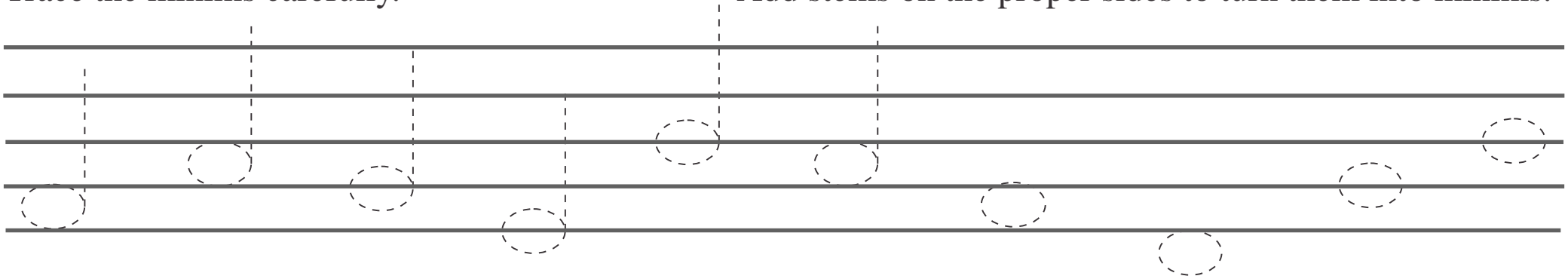

Add stems on the proper sides to turn them into minims.

Notes that are written higher than the middle line have stems that go down on the left.

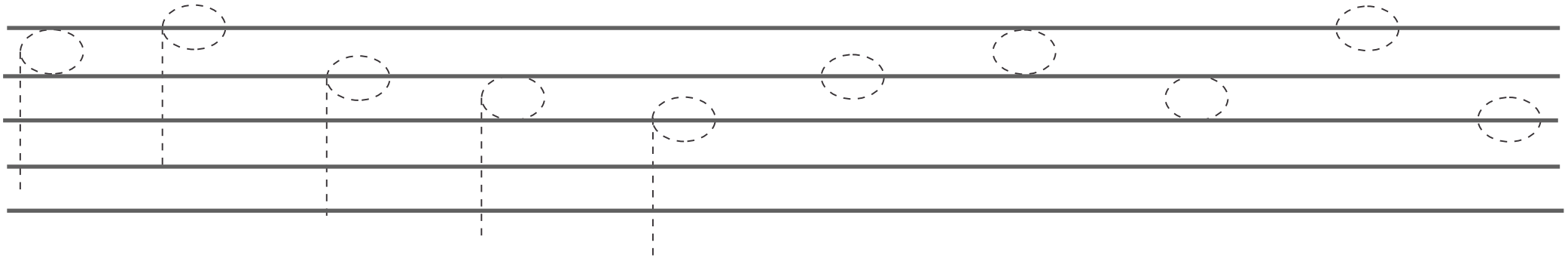

Notes that are written on the middle line can have their stems going up or down.

Turn two semibreves into minims.

Can you turn three minims into crotchets?

music fun

Let's Learn About Notes

Sheet 5

Name .....

Note Properties

Semibreve or **Whole note**	𝅝	One note = 4 ♩ beats
Minim or **Half note**	𝅗𝅥 𝅗𝅥	Two notes = 4 ♩ beats
Crotchet or **Quarter note**.	♩ ♩ ♩ ♩	Four notes = 4 ♩ beats
Quaver or **Eighth note**	♪ ♪ ♪ ♪ ♪ ♪ ♪ ♪	Eight notes = 4 ♩ beats

Fill in the missing notes …

𝅝

𝅗𝅥 .....

..... ♩ ..... ♩

..... ♪ ..... ♪ ♪ .... ♪

Tick the correct answers and cross the incorrect answers.

♩
- Crotchet ☐
- Whole note ☐
- One crotchet beat ☐

𝅝
- 4 crotchet beats ☐
- Eighth note ☐
- Semibreve ☐

𝅗𝅥
- Half note ☐
- 4 crotchet beats ☐
- Minim ☐

♪
- Quaver ☐
- 2 crotchet beats ☐
- Whole note ☐

Draw a note that is worth 4 crotchet beats	Draw a minim	Draw a quarter note
Draw an eighth note	Draw a note that is worth one crotchet beat	Draw a semibreve
Draw two notes that add up to one crotchet beat	Draw a half note	Draw two notes that add up to two crotchet beats

Let's Learn About Notes
Sheet 6

Name .....

Writing Music

The notes in each bar have to add up to four beats.
Can you decide which notes need to go in each bar?

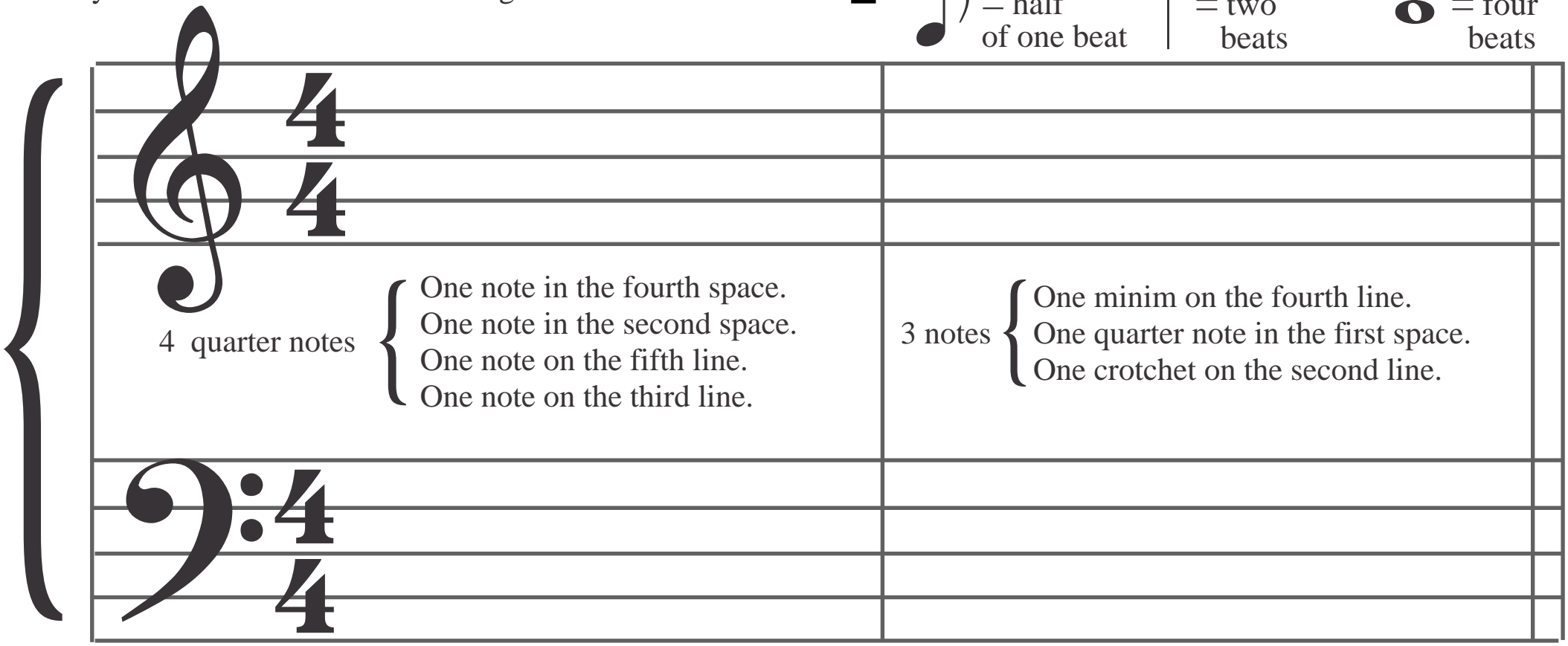

4/4

= one beat

= one beat

= three beats

= half of one beat

= two beats

= four beats

4 quarter notes
- One note in the fourth space.
- One note in the second space.
- One note on the fifth line.
- One note on the third line.

3 notes
- One minim on the fourth line.
- One quarter note in the first space.
- One crotchet on the second line.

3 notes
- One dotted minim in the third space.
- Two quavers together in the first space.

One whole note on the first line.

How many crotchets are there on this sheet? .....

Let's Learn About Notes

Sheet 7

Name .....

Can you help three of these notes to FIND THE WAY HOME?

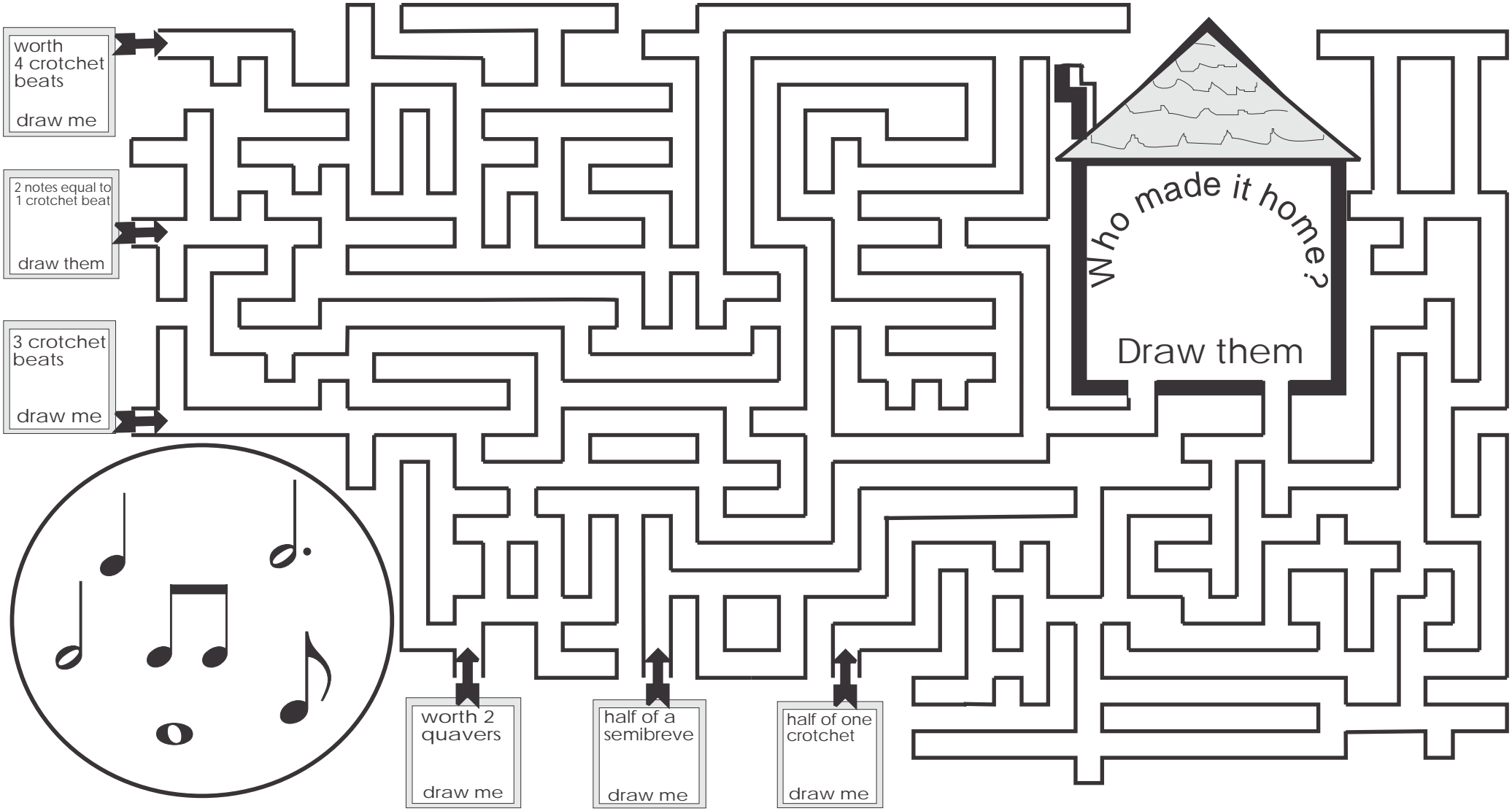

Draw the correct notes in their boxes first. You can find all of them in the circle on this page.

Let's Learn About Notes
Sheet 8

Name .....

Crossword Puzzle

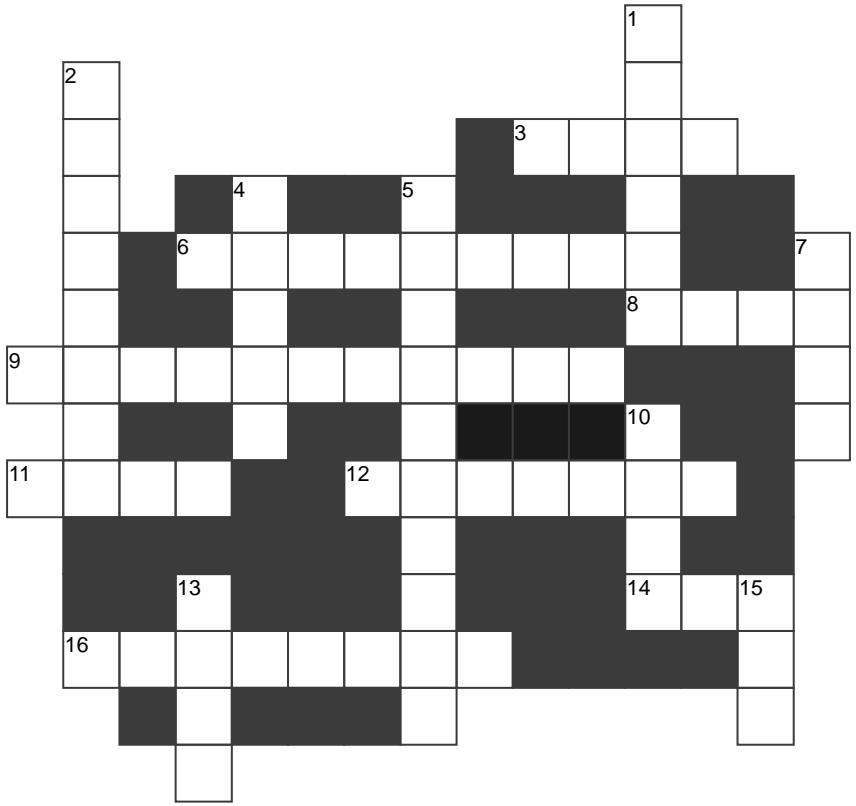

ACROSS

3. This part of a quaver is called the _ _ _ _

6. A semibreve can be called this (2 words)

8. Silence in music is shown by a _ _ _ _

9. A note worth three crotchet beats (2 words)

11. Two quavers are joined by a _ _ _ _

12. A crotchet is called a _ _ _ _ _ _ _ note

14. A _ _ _ after a note lengthens it by half of its value

16. Four of these have the same value as a whole note or semibreve

DOWN

1. This note is a:

2. A minim is also called a _____

4. A dotted minim has _ crotchet beats

5. What is this note called?

7. This part of a note is the _ _ _ _

10. This part of a note is the _ _ _ _

13. A minim is worth _ _ _ _ quavers

15. A semibreve is worth _ _ _ minims

Draw a picture of 9 across

Draw a picture of 5 down

Draw a picture of a note that has no stem and is worth two minims

Name this note .....

Let's Learn About Notes
Sheet 9

Counting Notes

Name .....

Notes that add up to one crotchet beat:

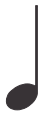

One crotchet, or quarter note, gets one beat.

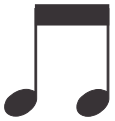

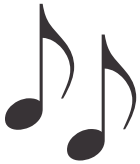

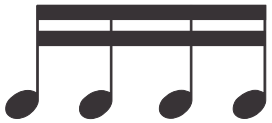

Two quavers, or quarter notes, together get the same number of beats as one crotchet.
One beat

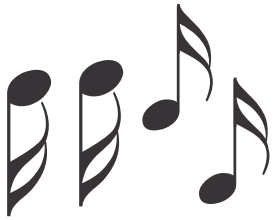

Four semiquavers, or 16th notes, get the same number of beats as one crotchet.
One beat

How many crotchets are on this sheet? .....

Draw the note that makes these groups add up to one crotchet beat

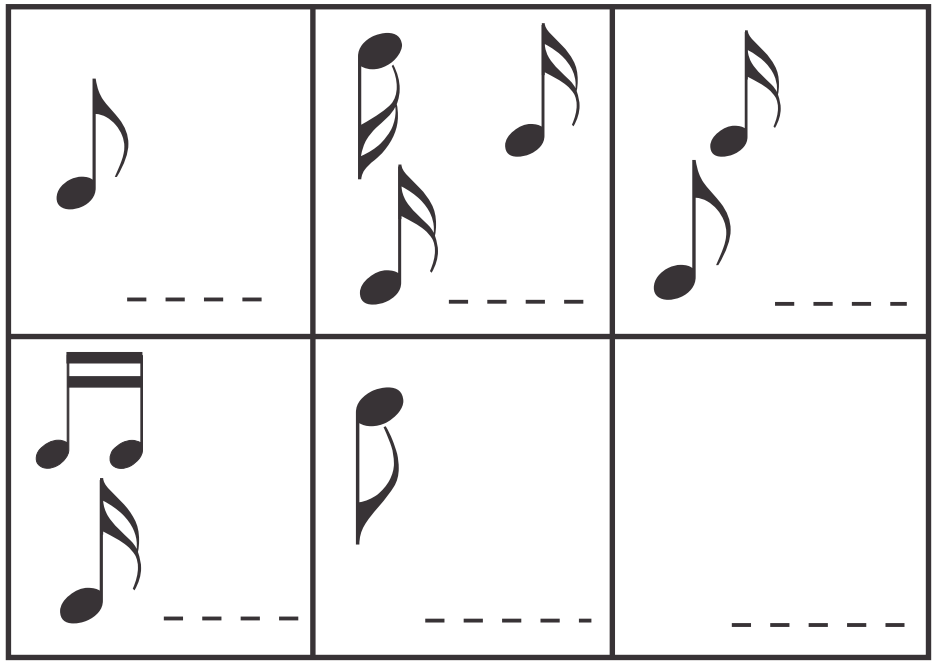

Each group has to add up to one crotchet beat. Cross out any notes that are not needed.

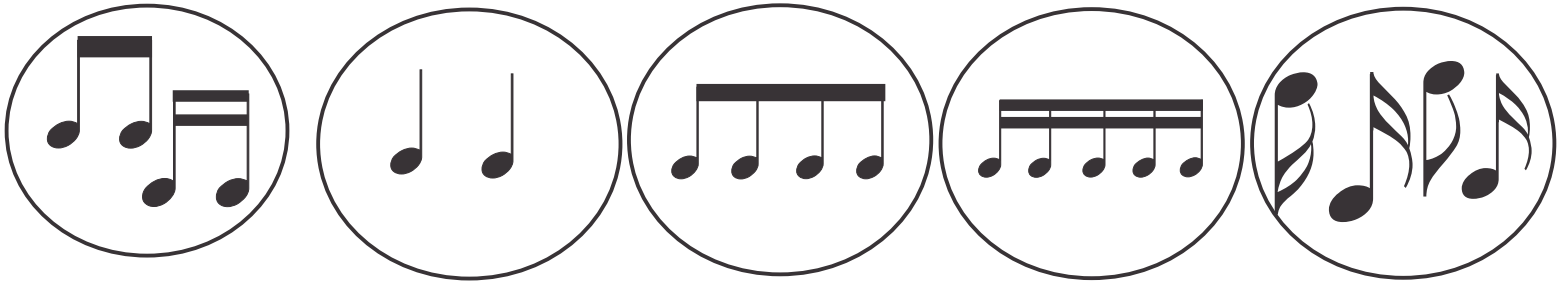

Draw a quaver

Draw a semiquaver

Draw two semiquavers joined

music fun

Let's Learn About Notes

Sheet 10

Name .....

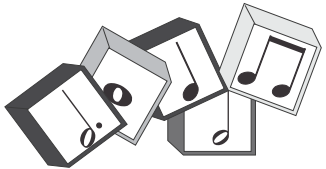

Notes and Beats in $\frac{4}{4}$ time

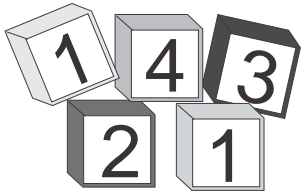

Match the NOTE blocks and BEAT blocks together.

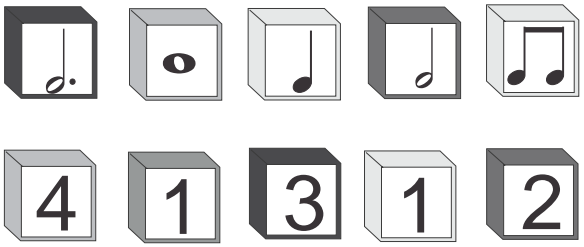

Draw lines joining the notes with the correct beats.

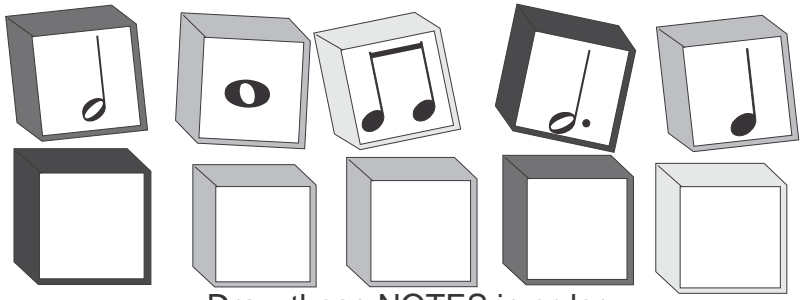

Draw these NOTES in order.
The shortest note first and the longest note last.

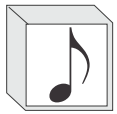

Can you draw TWO of these notes joined together?

Can you draw FOUR of these notes joined together?

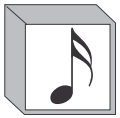

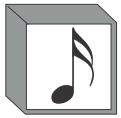

This note is a .....

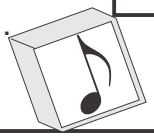

This note is a .....

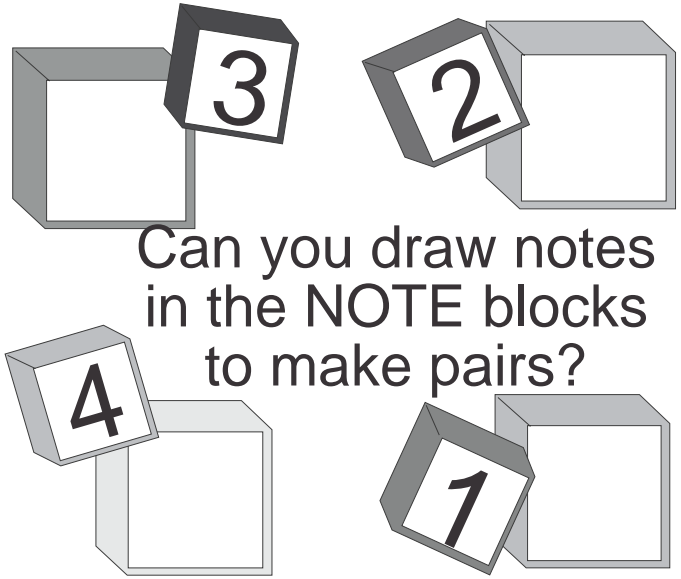

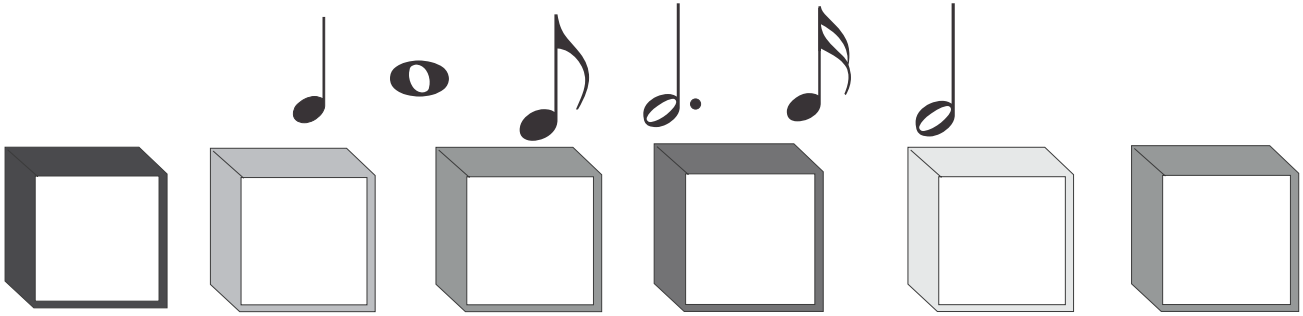

Can you draw notes in the NOTE blocks to make pairs?

Draw these notes into their boxes.
The longest note first and the shortest note last.

Let's Learn About Notes

Sheet 11

Name.....

Double Puzzle

Find the names of each of these notes.
Write all the remaining letters below
in the same order. They spell a message.

d	o	n	e	c	s	r	s	o
o	t	c	h	e	e	t	e	i
t	m	i	n	i	m	s	m	w
t	o	r	t	h	i	t	i	h
e	e	s	a	m	q	e	b	a
d	s	t	w	o	u	q	r	u
m	a	v	e	r	a	s	e	j
i	o	i	n	e	v	d	v	t
n	q	u	a	v	e	r	e	o
i	g	e	t	h	r	e	r	♫
m	c	r	o	t	c	h	e	t

_ _ _ _ _ _ _ _ _ _ _ _ _ _

_ _ _ _ _ _ _ _ _ _ _ _ _ _

_ _ _ _ _ _ _ _ _ _

_ _ _ _ _ _ _ _ _ _ _ _ _ _

Draw These

Whole note

quarter note

16th note

dotted minim

crotchet

half note

two quavers joined

four semiquavers joined

Draw the longest note.

Draw the shortest note.

Let's Learn About Notes
Sheet 12

Name .....

Note Identification

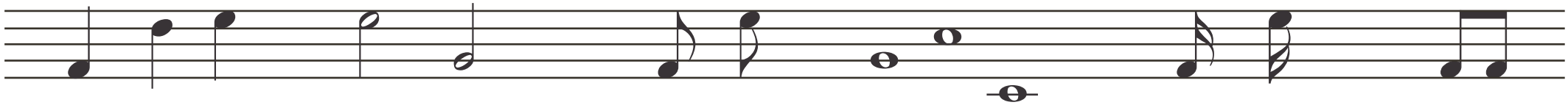

Write both names for these notes.

....

....

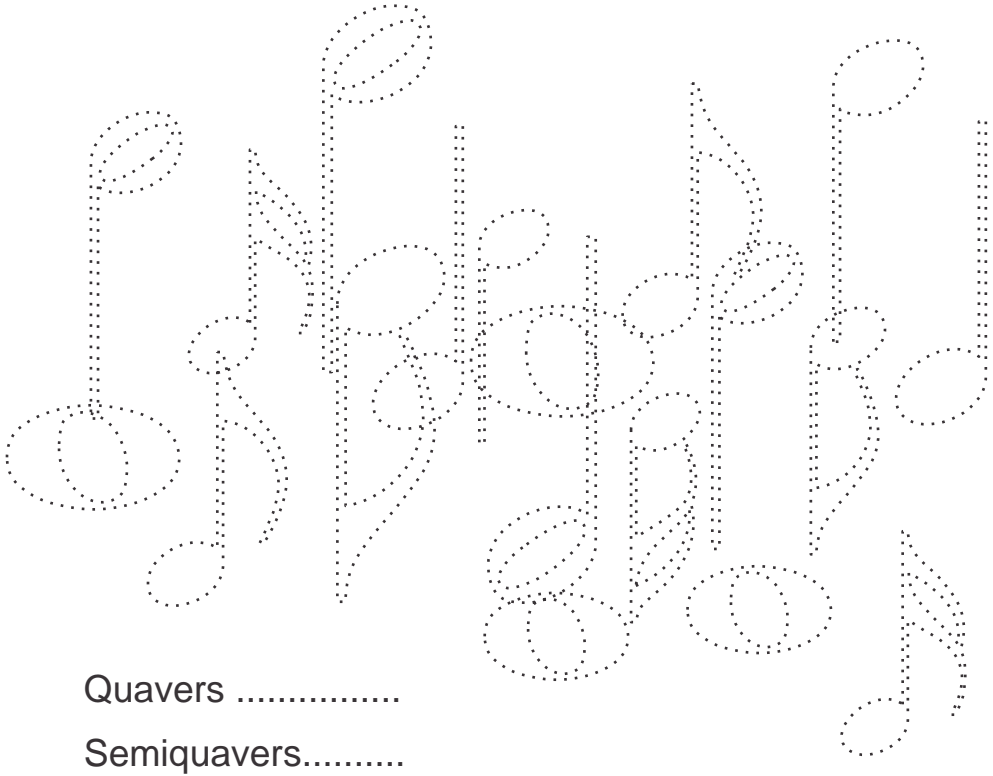

Trace these notes

Use your coloured pencils to trace and colour:
Semibreves blue
Minims green
Crotchets red
Quavers orange
Semiquavers purple

How many did you find?

Semibreves .....

Minims .....

Crotchets .....

Quavers .....

Semiquavers.....

Draw a semibreve in a space and a minim on a line.

Draw four crotchets. Two with stems going up and two with stems going down

Draw one quaver on the 4th line and one semiquaver in the 1st space.

Let's Learn About Notes
Sheet 13

Name .....

Some Sums

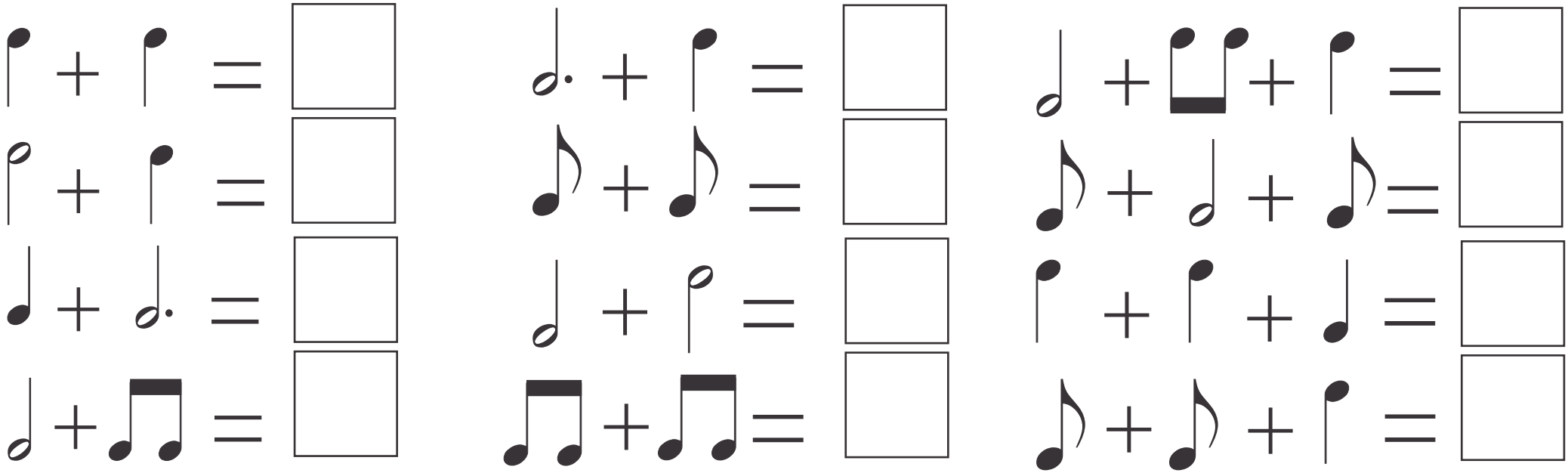

Are you good at adding up?
Choose from the answer boxes at the bottom of this sheet.
Cross out each answer as you use it. Use each answer only once.

Can you solve this problem?

If you turned every minim on this sheet into crotchets,

how many crotchets would there be? .....

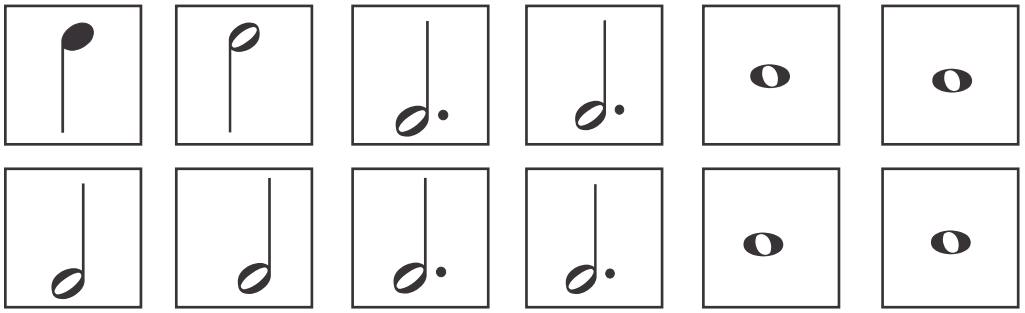

Here are your answer boxes: